Practice Problems for X-Y Coordinates and Graphs
from www.topmath.info

1 A line going through (3,-5) has a slope of -3. What is the Y intercept of the line?

2 What is the equation of the line whose X intercept is (-9,0) and whose Y intercept is (0,4) ?

3 What point is 3 units below (7,10)?

4 What point is 2 units to the left of (5,7)?

5 The points (-21,-15), (-11,-15), and (-21,-18) are three corners of a rectangle. What is the fourth point?

Please e-mail comments and suggestions to: **edu@ezlink.com**

Practice Problems for X-Y Coordinates and Graphs
from www.topmath.info

6 What point is 1 units below (-20,-11)?

7 What point is 9 units to the left of (-6,1)?

8 What is the slope of the line x = -y?

9 What is the slope of the line y = x/2 ?

10 What is the slope of the line whose equation is 4x - y = 8?

Practice Problems for X-Y Coordinates and Graphs
from www.topmath.info

11 What is the slope of the line y = x/3 ?

12 What is the slope of the line y = x/10 + 14 ?

13 What is the slope of the line y = x/2 + 17 ?

14 What are the coordinates of the point at which the line that contains (-3,-4) and (1,-7) passes through the Y axis?

15 A line going through (5,9) has a slope of -3. What is the Y intercept of the line?

Practice Problems for X-Y Coordinates and Graphs
from www.topmath.info

1 ANSWER: (0,4). EXPLANATION: The Y axis is 3 units to the left of point (3,-5). Because it is to the left, we multiply 3 by the negative of the slope (3) to see that the line moves by 9 units in the Y direction from the given point to the Y intercept. Add this to the Y coordinate of (3,-5) to get the Y coordinate of the Y intercept.

2 ANSWER: Y = 4X/9 + 4. EXPLANATION: In going from the X intercept to the Y intercept, the line changes by 4 in the Y direction, and by 9 in the X direction. The slope is therefore 4/9, and the Y intercept is given as 4.

3 ANSWER: (7,7)

4 ANSWER: (3,7)

5 ANSWER: (-11,-18). EXPLANATION: Since one X value appears twice, and one Y value appears twice, the fourth point must be the one that would make the other X and Y values appear twice in the completed list of points.

Please e-mail comments and suggestions to: **edu@ezlink.com**

Practice Problems for X-Y Coordinates and Graphs
from www.topmath.info

6 ANSWER: (-20,-12)

7 ANSWER: (-15,1)

8 ANSWER: -1

9 ANSWER: 1/2

10 ANSWER: 4. EXPLANATION: Subtract 4x from each side to make the equation read -y = -4x + 8. Now multiply both sides by -1, and the equation reads y = 4x - 8. This is now in the form y = mx + b, where m (4) is the slope.

Practice Problems for X-Y Coordinates and Graphs
from www.topmath.info

11 ANSWER: -1/3

12 ANSWER: 1/10

13 ANSWER: -1/2

14 ANSWER: (0,-6 1/4). EXPLANATION: The X-coordinate of the Y-intercept will be 0, by definition. The slope of the line is the change in Y divided by the change in X, in this case, (-7 - -4) / (1 - -3), which equals -0.75. Going from the first point, (-3,-4), to the Y axis requires a move of 3 units in the X direction. Multiplying this value by the slope, we see that we must move by -2.25 units in the Y direction from (-3,-4), which means the line intersects the Y axis at (0,-6 1/4).

15 ANSWER: (0,24). EXPLANATION: The Y axis is 5 units to the left of point (5,9). Because it is to the left, we multiply 5 by the negative of the slope (3) to see that the line moves by 15 units in the Y direction from the given point to the Y intercept. Add this to the Y coordinate of (5,9) to get the Y coordinate of the Y intercept.